When driving a motor vehicle, what is the minimum safe following distance to maintain when following another vehicle?

- A. A distance determined by means of the two second rule.
- B. A driver may drive as close as possible so that over taking will be easier.
- C. Five metres at 100km/h

A

The driver of a vehicle shall not cross a public road unless…

- A. He/she looks and signals his/her intentions and then moves onto the roadway.
- B. The road is clear of moving traffic for a sufficient distance to allow him/her to cross the road without obstructing or endangering any traffic.
- C. He/she looks into the rear view mirror, engages gears and accelerates so that he/she can enter the road.

B

The use of a temporary sign implies that for some reason…

- A. Circumstances on the road are not normal.
- B. Traffic has to move slowly.
- C. The rules of the road do not apply.

A

Which statement is correct?

- A. A heavy motor vehicle may not be used on a public road if it is fitted with a spot lamp which can emit a beam of light that can be deflected in any direction.
- B. A heavy motor vehicle may be fitted with a spot lamp to warn others off road works.
- C. A heavy motor vehicle may be fitted with a spot lamp to add an extra beam when it is raining.

A

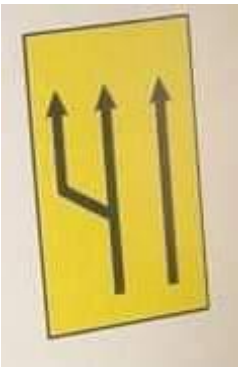

When approaching this sign, the driver knows that…

- A. A lane is added to the left of a two-way roadway.
- B. The people driving on the left side of the road must turn left.
- C. Vehicles may be overtaken on the left side from there on.

A

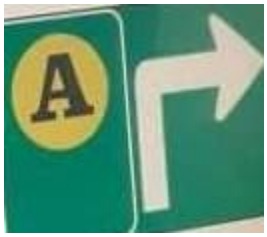

This sign shows that the driver of the vehicle that…

- A. At at the next intersection the driver must turn right.
- B. The road turns to the right only
- C. There is an alternative route at the next intersection to the right.

C

In order to draw attention, the background of temporary signs is usually…

- A. White.
- B. Yellow.
- C. Red.

B

When control number 9 is used, the distance it takes the driver of a motor vehicle to stop is…

(i) longer on a wet road than on a dry road.
(ii) longer if the vehicle is travelling at a higher speed.
(iii) longer if the vehicle is loaded.
SELECT THE CORRECT COMBINATION.

- A. All of the above are correct.
- B. None of the above are correct.
- C. Only (i) is correct.

A

The lights of your vehicle parked on a public road between sunset and sunrise should not be kept lit when the vehicle is parked…

(i) 10m from a lit street lamp
(ii) next to the roadway of the road
(iii) in a demarcated parking area
SELECT THE CORRECT COMBINATION

- ○ A. Only (i) and (iii) are correct.
- ○ B. Only (ii) and (iii) are correct
- ● C. All of the above are correct

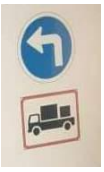

When the driver sees this sign he/she must…

- ● A. Turn left at the next road if he/she drives a delivery vehicle.
- ○ B. Turn left is he/she drives a goods vehicle.
- ○ C. Turn left at the stop sign.

A

If you only have a learner's licence for a heavy motor vehicle…

(i) then there must be someone with you in the vehicle with the same driving licence.
(ii) you are not allowed to drive on the freeway
(iii) no passengers are allowed with you in the vehicle

SELECT THE CORRECT COMBINATION

- ○ A. All of the above are correct.
- ● B. Only (i) is correct.
- ○ C. Only (ii) and (iii) are correct

B

When moving off from a stationary position at the side of the road, what is the responsibility of the driver?

- ● A. The driver must ensure that it is safe and that he/she will not interfere with traffic approaching from any direction.
- ○ B. The driver must join other traffic as quickly as possible.
- ○ C. The driver must indicate his/her intention and then move off.

A

What should a driver consider when following another vehicle

- ● A. The driver should follow at safe distance and be able to stop the vehicle safely in an emergency or should the vehicle in front slow down or stop.
- ○ B. The driver should be able to see the rear tyres of the vehicle in front.
- ○ C. The driver should follow another vehicle keeping three car lengths behind.

A

A temporary sign…

- A. Has the same significance as a permanent sign.
- B. Need not be taken seriously at all times of the day.
- C. Is of less consequence to road users than a permanent sign.

A

When is overtaking prohibited?

- A. When approaching any place where passing could cause a hazard to traffic approaching from the opposite direction.
- B. When passing a school.
- C. When driving at night.

A

Which one of the following statements is correct?

- A. Pedal cycles are not permitted on a freeway.
- B. Racing cycles may be ridden on a freeway during the day only.
- C. Pedal cycles may not be ridden on the shoulder of the freeway.

A

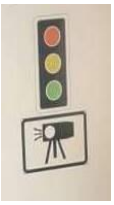

This sign shows you that…

- A. The taking of photographs is not permitted.
- B. There is a photographic studio.
- C. There is a camera monitoring the intersection at the traffic light.

C

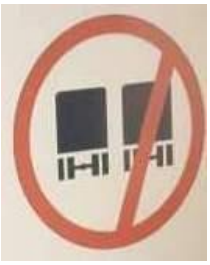

This sign shows the drive that…

- ○ A. The driver may not overtake goods vehicles
- ○ B. A goods vehicle may not overtake any other vehicle
- ● C. There may not be any overtaking by goods vehicles

C

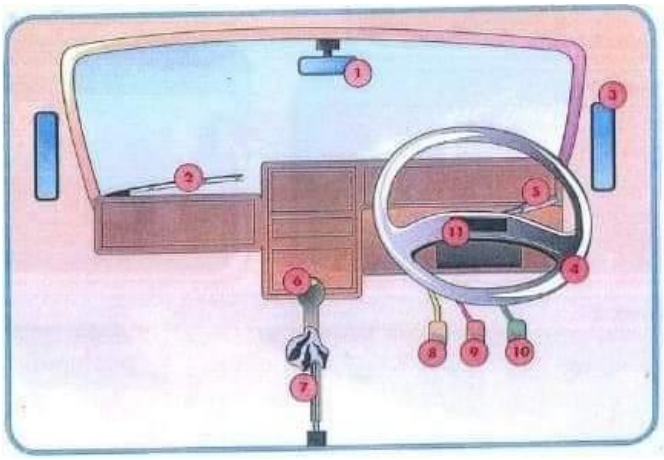

Which controls must you use when there is a sharp turn in the road?

- ○ A. 1, 3, 5, 6, and 8 only.
- ○ B. 3, 6, 5, 9, and 10 only.
- ● C. 1, 3, 4, 6, 8, 9 and 10 only.

C

How far may you park from the left edge of the roadway outside an urban area?

- ○ A. Not more than 450mm from the edge of the roadway.
- ○ B. A vehicle may not be parked in the roadway unless in a parking area.
- ● C. Not more than 1m from the edge of the roadway.

C

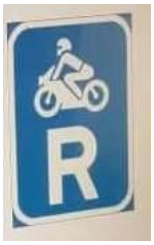

This sign shows to riders of motor cycles that…

- ○ A. They have preference in that part of the road.
- ● B. They must use that part of the road
- ○ C. There is parking for motorcycles there.

B

What type of heavy motor vehicle or combinations of motor vehicles are restricted to travel at a maximum speed of 80km/h?

- A. An articulated motor vehicle of which the gross combination mass of truck-tractor exceeds 9000kg.
- B. Only vehicles carrying goods which belong to the government and traffic police.
- C. Any heavy motor vehicle carrying goods.

A

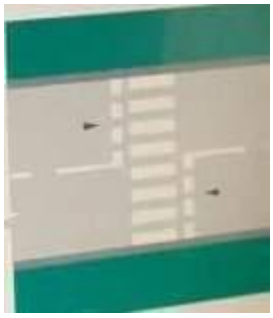

Before this road marking one would usually find the following sign…

- A. A marked pedestrian crossing ahead.
- B. You must be on the lookout for cyclists.
- C. Level crossing ahead.

A

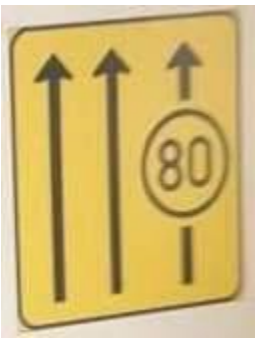

This sign indicates to the driver of a vehicle that…

- A. The maximum speed limit in the right-hand lane is 80km per hour.
- B. The minimum speed limit in the right-hand lane is 80km per hour.
- C. The minimum speed limit in the right-hand lane is temporarily 80km per hour.

A

What is the duty of a driver when re-filling the fuel tank with petrol or inflammable fuel?

- A. The driver may not cause or allow the engine top run whilst petrol or other inflammable fuel is being transferred to the fuel tank.
- B. He/she may only allow the engine to run if diesel is being transferred to the fuel tank.
- C. He/she may start the engine whilst petrol or other inflammable fuel is being transferred to check if the fuel tank is full.

A

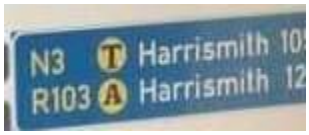

This sign indicates…

- A. How much toll you will have to pay.
- B. Which way all vehicles have to go.
- C. A toll road and an alternative for a toll road.

C

Which of the following statements is correct? A silencer…

- A. Need not be fitted.
- B. With a small hole is acceptable.
- C. Must be fitted to a vehicle to restrict engine noise to acceptable levels.

C

Heavy motor vehicles must be equipped with an efficient exhaust silencer, which:

- A. Does not have to be maintained , as long as it does not make a noise.
- B. Must be so maintained that it does not cause a vibration in the cab.
- C. Must be so maintained that the exhaust gas or smoke does not leak into the driving cab or passenger compartment of the vehicle.

C

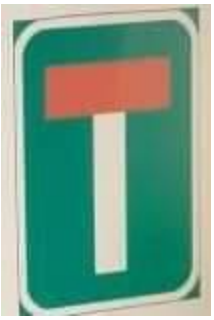

This type of sign is known as…

- ○ A. A regulatory sign.
- ○ B. A warning sign
- ● C. An information sign.

C

What is the function of a clutch?

- ● A. It is used to disengage the engine from the transmission.
- ○ B. It is used to reduce the speed of a vehicle.
- ○ C. It is used to freewheel down a hill.

A

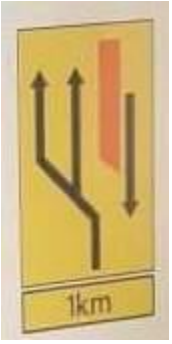

This sign indicates to the driver that there…

- ● A. Are obstructions to the road 1km ahead that affect the traffic movement.
- ○ B. Are obstructions in the road for 1km.
- ○ C. Are road works within 1km.

A

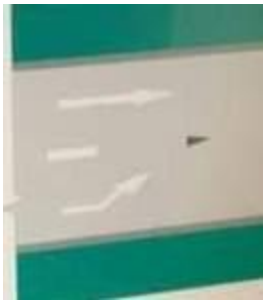

What will this road marking indicate to the driver?

- ○ A. No overtaking is permitted.
- ● B. Lanes are reducing from the right.
- ○ C. The vehicle in the right-hand lane has right of way.

B

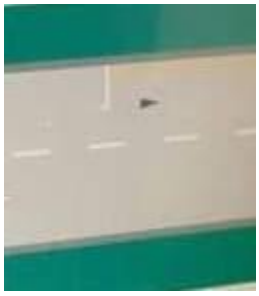

This road marking tells you that…

- ● A. You may never park next to the road indicated by the black arrow.
- ○ B. You may not stop next to the road over there.
- ○ C. The road is under construction.

A

What is the requirement regarding noise caused by a heavy motor vehicle?

- ○ A. A person may operate a vehicle causing excessive noise, but only at night.
- ● B. No person shall operate a vehicle on a public road in such a manner that it causes excessive noise.
- ○ C. A person may operate a vehicle causing excessive noise outside towns.

B

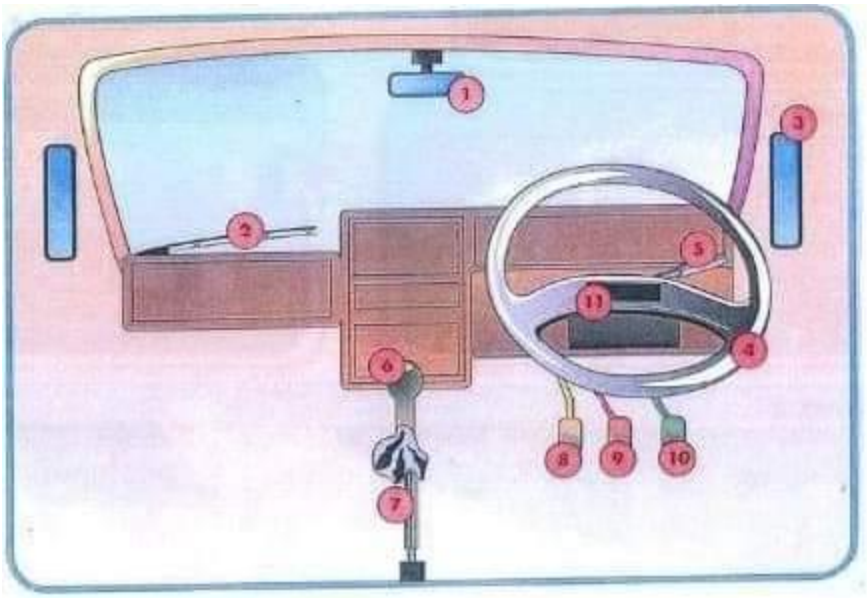

To select a gear, you must use numbers…

- A. 6 and 8
- B. 5 and 8
- C. 7 and 9

A

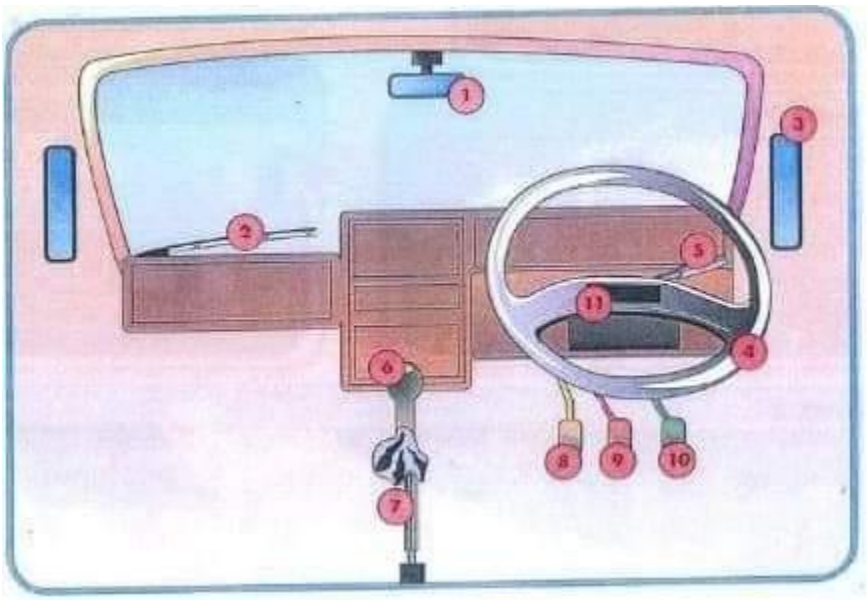

The following control is used to change the direction of the vehicle:

- A. 6
- B. 4

- C. 5

B

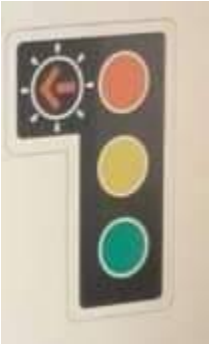

When the robot is red and the red arrow flashes to the left as indicated in the picture, it shows you that…

- A. You don't have to stop and you may just turn left.
- B. You must stop behind the line and proceed left if it is safe to do so even if the red light is on.
- C. You must slow down and then turn left without yielding to other traffic.

B

Trailers if which the gross vehicle mass does not exceed 10 000kg …

- A. Shall be fitted with yellow reflective material to the sides and the rear os the vehicle.
- B. Shall be fitted with yellow reflective material to the sides of the vehicle only.
- C. Are not required to fit yellow reflective material to the vehicle.

A

When seeing this sign the driver knows that he/she must…

- A. Proceed on the left side of the road.
- B. Keep in the left lane only.
- C. Pass to the left of the obstacle on which the sign has been placed.

B

This sign indicates to a driver that a high speed exit is … ahead.

- A. 1km
- B. 100 metres
- C. 10 metres

B

When is it permissible to park in a "No Stopping" area?

- A. Parking is permissible, however, only stopping is not permissible.
- B. Only if no other parking area is available.
- C. It is not permissible to park where stopping is not permitted.

C